සියලුම හිමිකම් ඇවිරිණි / All Rights Reserved

වයඹ පළාත් අධ්‍යාපන දෙපාර්තමේන්තුව Provincial Department of Education

වයඹ පළාත් අධ්‍යාපන දෙපාර්තමේන්තුව
Provincial Department of Education - NWP

දෙවන වාර පරීක්ෂණය - 6 ශ්‍රේණිය - 2017
Second Term Test - Grade 6 - 2017

Name/Index No:..... **Western Music** **Time:- 02 hours**

Part I

Underline the correct answer.

01. Which of the following is generally used for right hand
(1) Treble clef (2) Bass clef (3) Tenor (4) Alto clef

02. In which of the following clefs is middle C written below the stave
(1) Treble clef (2) Bass clef (3) Tenor clef (4) Alto clef

03. Which of the following is a national function
(1) Birthday party (2) Independence day (3) Prize giving (4) Sports meet

04. A religious function that falls in the month of May
(1) Vesak (2) Christmas (3) Deepavali (4) New year

05. How many spaces are there in a stave
(1) 5 (2) 4 (3) 3 (4) 2

Fill in the blanks with correct word chosen from the bracket.
(2nd/ middle C/ Staff/ Sounds/ Semibreve)

06. 2 minims are equal to one .....

07. Birds ..... are pleasant to the ear.

08. Another name for "Stave" is .....

09. ..... is found in the center of the Great staff.

10. The Treble clef starts on the ..... line.

Match "A" with "B" correctly

	A			B
11.	Bird sound	( )	(a)	Bass drum
12.	Blowing instrument	( )	(b)	One count
13.	Musical Alphabet	( )	(c)	Pleasant
14.	Value of a crotchet	( )	(d)	Seven letters
15.	Percussion instrument	( )	(e)	Recorder

Mark 4 or 5

16. A double the value of a crotchet is Minim ( )

17. Silence is indicated by rest ( )

18. A bomb blast is a unpleasant sound ( )

19. Crotchet rest could be written in two ways ( )

20. Another name for Treble clef is G clef ( ) (20 marks)

Part II

Answer three of the following including the first question.

01. (a) Name two Religious functions.

(i) .....

(ii) .....

(b) Name two pleasant sounds.

(i) .....

(ii) .....

(c)

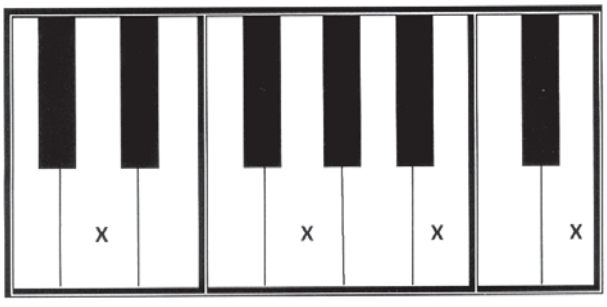

Write the letter name on each key marked X

(d) Draw a picture of any percussion instrument. (10 marks)

02. (a) Name these signs and symbols.

(Time signatures/Sharp/Clefs/Notes/Bar lines/ Rests)

(i)

(ii)

(iii)

(iv) $\frac{2}{2}$ $\frac{2}{4}$ $\frac{3}{4}$

(v) 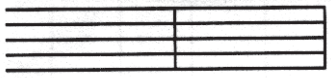

(vi) ♯ (6 marks)

(b) Match notes and rests

A	**B**
𝅗𝅥	𝄽
𝅝	𝄾
𝅘𝅥	𝄼
𝅘𝅥𝅮	𝄻

(04 marks)

03. Answer the following questions.

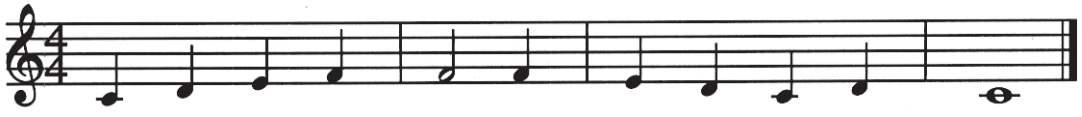

(a) Name all the notes .....

(b) In which clef is this melody written .....

(c) How many bars are there in the melody .....

(d) Mow many Middle C notes are in, all .....

(e) Count the number of Crotchet notes in the whole song .....

(10 marks)

04.

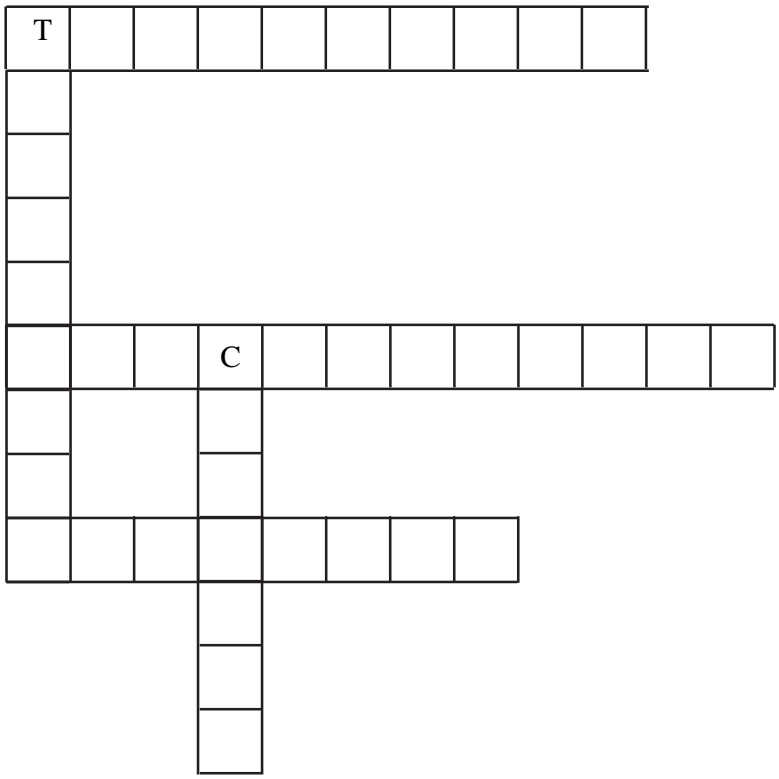

Complete the puzzle

Across	Down
Glockenspiel	Triangles
Side drum	Celesta
Tambourine	

(10 marks)

සියලුම හිමිකම් ඇවිරිණි / All Rights Reserved

වයඹ පළාත් අධ්‍යාපන දෙපාර්තමේන්තුව Provincial Department of Education - NWP

දෙවන වාර පරීක්ෂණය - 6 ශ්‍රේණිය - 2017

Second Term Test - Grade 6 - 2017

Western Music - Answer Paper

paper I

01	1	06.	Semibreve	11.	c	16.	4
02.	1	07.	Sounds	12.	e	17.	4
03.	2	08.	Staff	13.	d	18.	4
04.	1	09.	Middle C	14.	b	19.	4
05.	2	10.	2nd	15.	a	20.	4

(20 marks)

paper II

01. (a) Christmas/Wesak/Ramazan/Taipongal/ MahaSivarathree/Hasji/Easter/Good Fri day/Poson/Deepavali

(b) Bird Song/Singing/Wind in the trees/ School Bell/Playing a Guitar/Waves of the Sea.

(c)

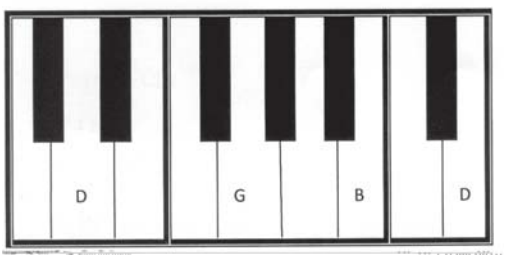

(d)

02. (a) (i) Clefs (ii) Notes

(iii) Rests

(iv) Time signatures

(v) Bar lines

(b)

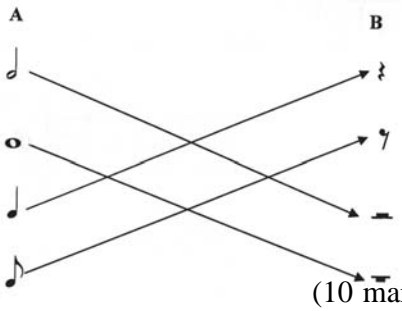

Match notes and rests

(10 marks)

03. (a)

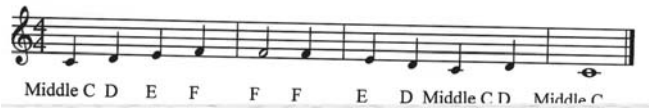

(b) Treble Clef

(c) 4 bars

(d) Therr

(e) Nine (10 marks)

04.

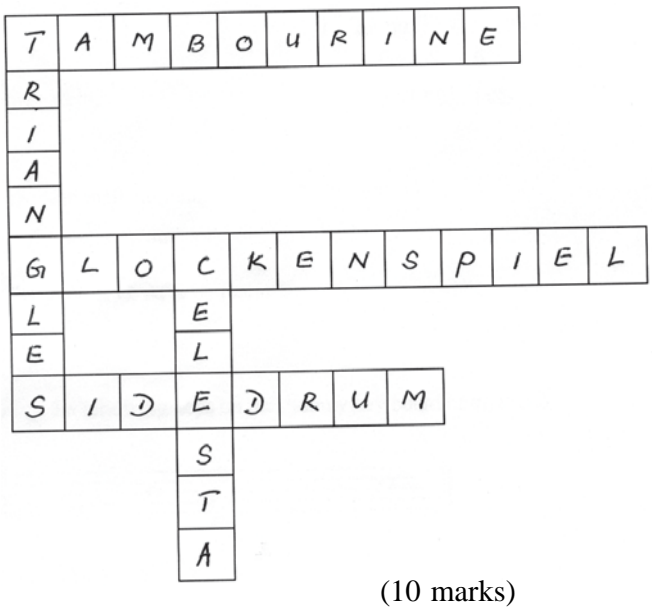

(10 marks)

සියලුම හිමිකම් ඇවිරිණි / All Rights Reserved

වයඹ පළාත් අධ්‍යාපන දෙපාර්තමේන්තුව

Provincial Department of Education - NWP

දෙවන වාර පරීක්ෂණය - 6 ශ්‍රේණිය - 2017

Second Term Test - Grade 6 - 2017

Western Music

Practical Test

01. Sing the National Anthem. (10 marks)

02. Play the note of G, A, B on Recorder. (10 marks)

03.

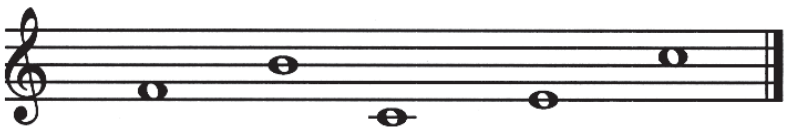

Identify the following keys on the dummy key board or on Piano.

(10 marks)

04. Teacher plays one of the following Songs. Student must clap the first beat.
* London Bridge
* Lavenders Blue
* Happy birthday to you (10 marks)

05. Student has to respond to any suitable music played by the teacher.
* Moving like a butterfly
* Hopping like a Rabbit etc., (10 marks)